TABLE QUIZ

TEAM NAME: _____

YOUR SCORE:	

Identify how many stars should be on the following flags:

No.	COUNTRY	FLAG	No. of STARS
e.g.	The United States of America		50
1.	Pakistan		
2.	Somalia		
3.	Turkey		
4.	Chile		
5.	Australia		
6.	Cuba		

7.	Vietnam		
8.	Samoa		
9.	New Zealand		
10.	Syria		
11.	Cameron		
12.	People's Republic of China		
13.	Panama		
14.	Algeria		
15.	Singapore		

TABLE QUIZ

TEAM NAME: _____

YOUR SCORE:	

Identify how many stars should be on the following flags:

No.	COUNTRY	FLAG	No. of STARS
e.g.	The United States of America		50
1.	Pakistan		1
2.	Somalia		1
3.	Turkey		1
4.	Chile		1
5.	Australia		6
6.	Cuba		1

7.	Vietnam		1
8.	Samoa		5
9.	New Zealand		4
10.	Syria		2
11.	Cameron		1
12.	People's Republic of China		5
13.	Panama		2
14.	Algeria		1
15.	Singapore		5