PICTURE QUIZ

Identify the twenty SPORTS AREAS below.

1……

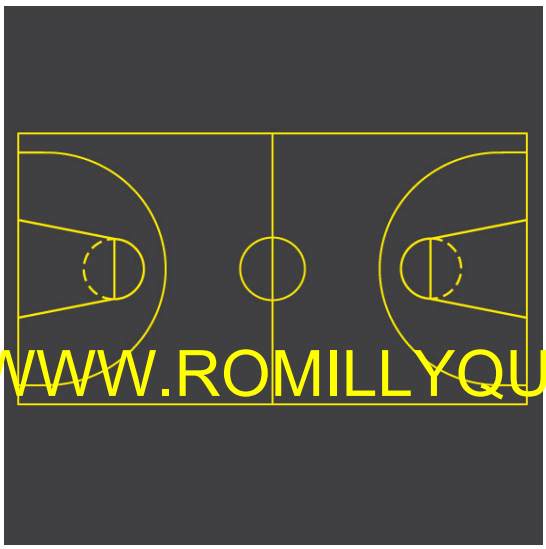

WWW.ROMILLYQUIZ.CO.UK

2……

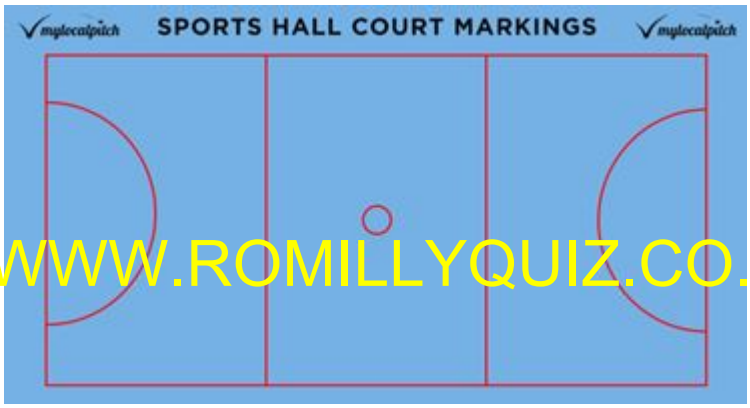

WWW.ROMILLYQUIZ.CO.UK

3……

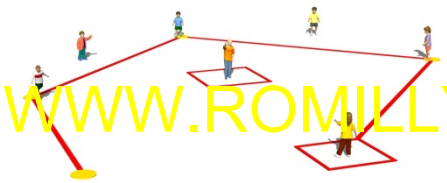

WWW.ROMILLYQUIZ.CO.UK

4……

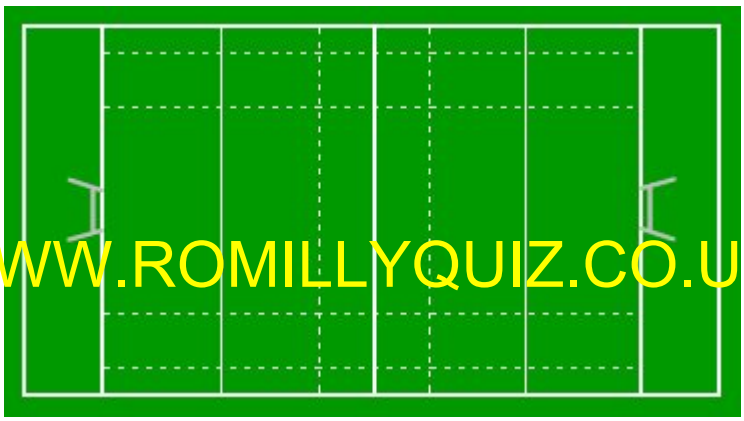

WWW.ROMILLYQUIZ.CO.UK

5……

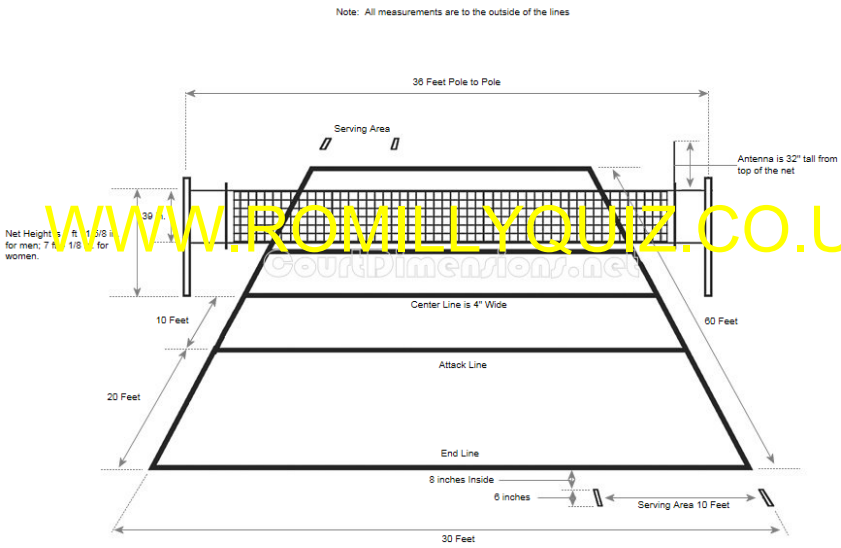

WWW.ROMILLYQUIZ.CO.UK

6……

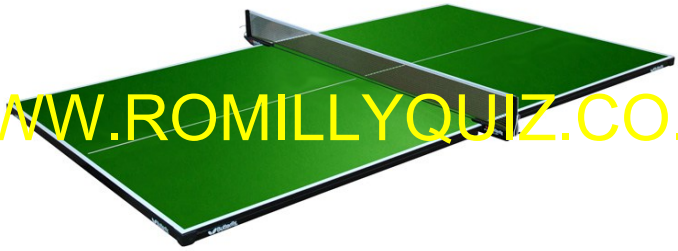

WWW.ROMILLYQUIZ.CO.UK

7……

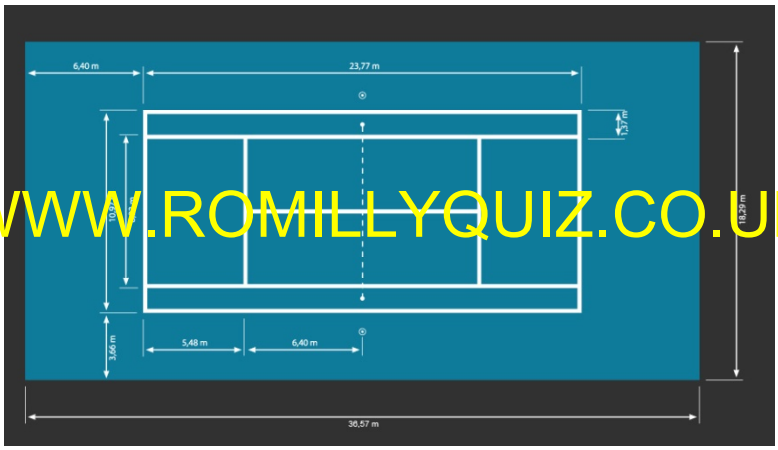

WWW.ROMILLYQUIZ.CO.UK

8……

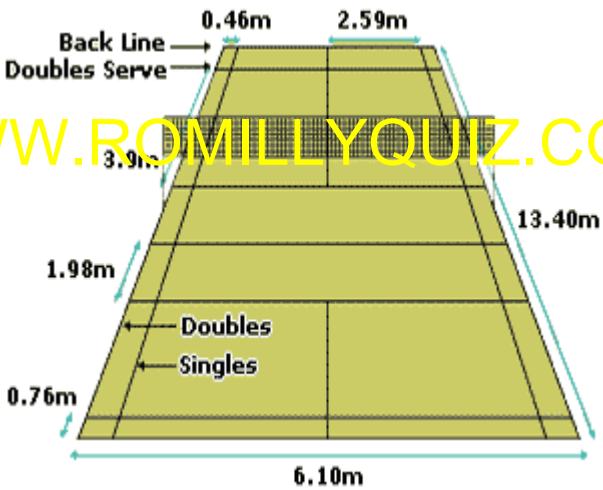

WWW.ROMILLYQUIZ.CO.UK

9……

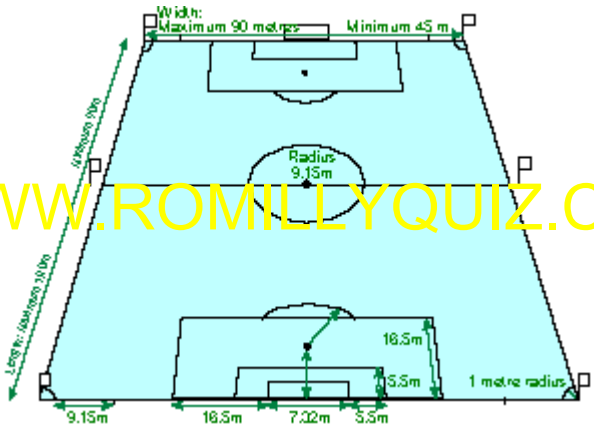

WWW.ROMILLYQUIZ.CO.UK

10……

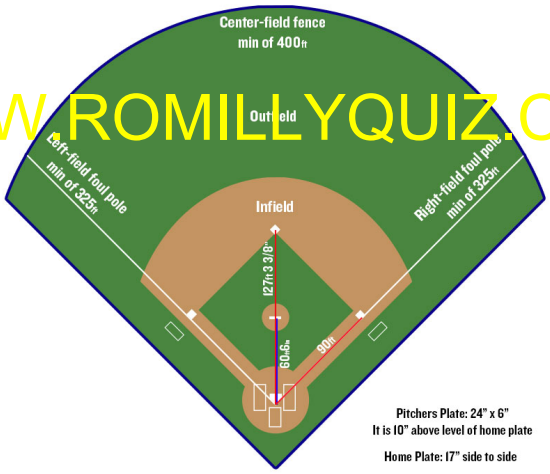

WWW.ROMILLYQUIZ.CO.UK

11……

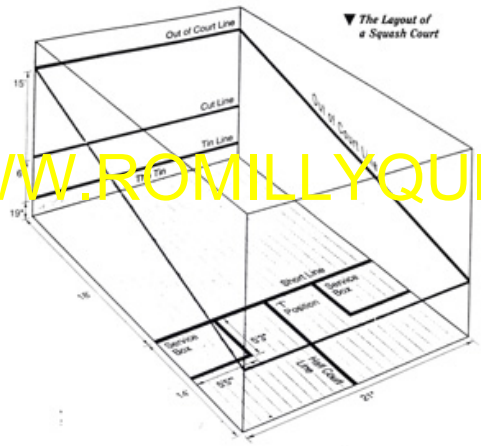

WWW.ROMILLYQUIZ.CO.UK

12……

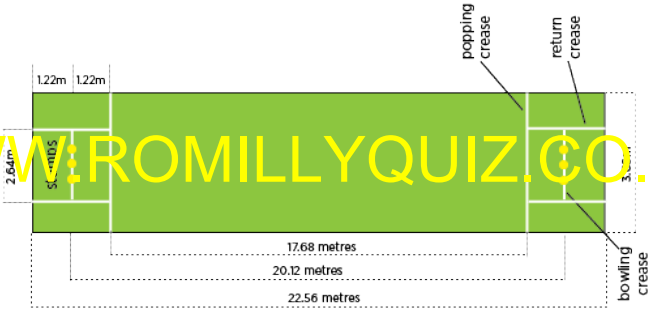

WWW.ROMILLYQUIZ.CO.UK

13……

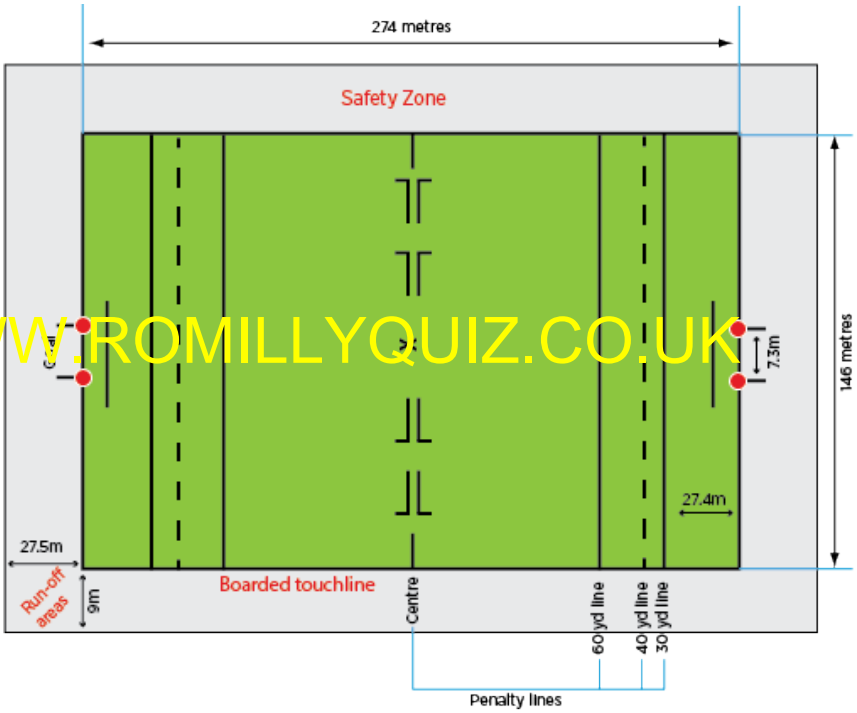

WWW.ROMILLYQUIZ.CO.UK

14……

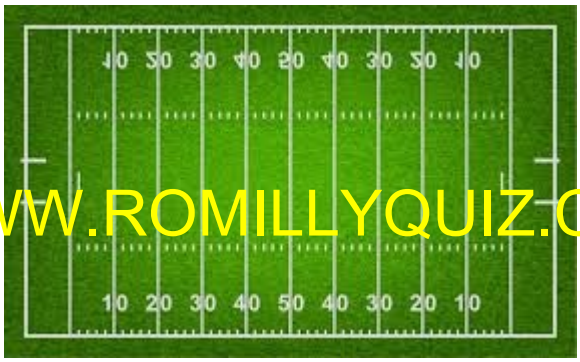

WWW.ROMILLYQUIZ.CO.UK

15……

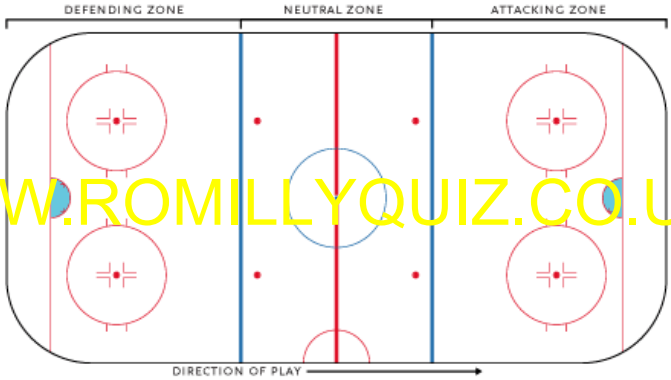

WWW.ROMILLYQUIZ.CO.UK

16……

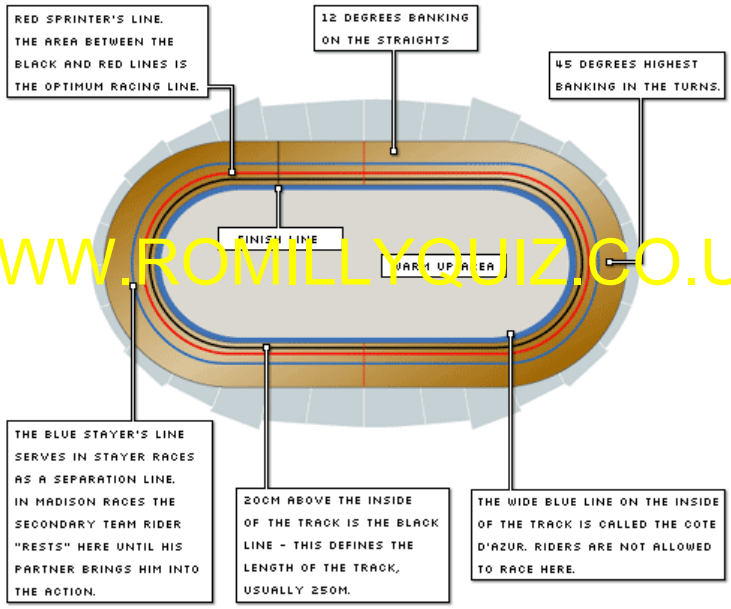

WWW.ROMILLYQUIZ.CO.UK

17……

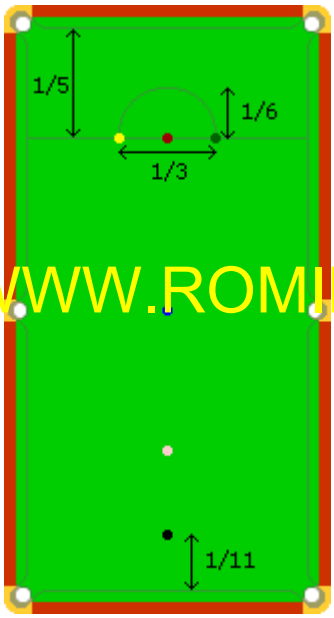

WWW.ROMILLYQUIZ.CO.UK

18……

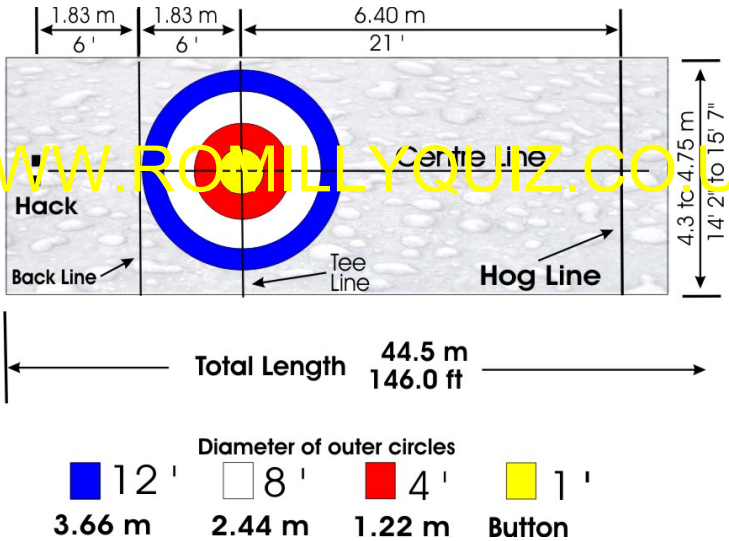

WWW.ROMILLYQUIZ.CO.UK

19……

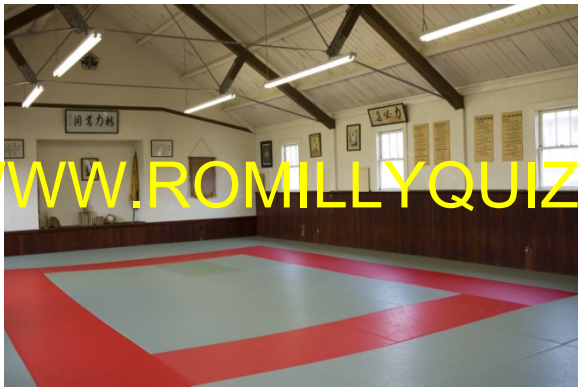

WWW.ROMILLYQUIZ.CO.UK

20……

PICTURE QUIZ

Identify the twenty SPORTS AREAS.

PICTURE	NAME
1	Basketball
2	Hockey
3	Netball
4	Rounders
5	Rugby
6	Volleyball
7	Table Tennis
8	Tennis
9	Badminton
10	Football
11	Baseball
12	Squash
13	Cricket
14	Polo
15	American Football
16	Ice Hockey
17	Cycling (Velodrome)
18	Snooker
19	Curling
20	Judo